NAME _____ DATE _____

ADDITION WORD PROBLEMS

Questions based on thinking and understanding.

1) In a basket there are 4 bananas and some mangoes in it. The total fruits are 9

a) Draw a picture to help you solve the problem.

Total fruits (9)

Bananas ( )	Mangoes ( )

9 – __ = __

b)

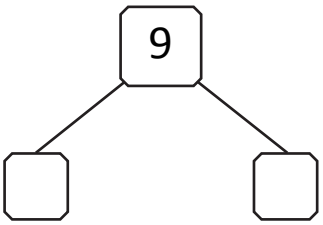

Draw a complete number bond that goes with this story.

c) Write an addition sentence to match the story.

__ + __ = 9

---

2) In an excursion 3 days spend in Bangalore and some days spend in Tirupati. The total days spend are 10 days?

a) Draw a picture to help you solve the problem.

Total days (10)

Bangalore ( )	Tirupati ( )

10 – __ = __

b)

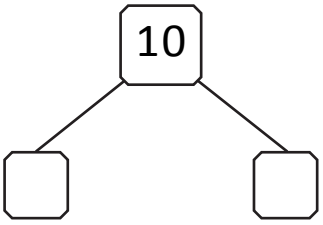

Draw a complete number bond that goes with this story.

c) Write an addition sentence to match the story.

__ + __ = 10

edubuzzkids.com © 2013. All Rights Reserved.